Add together

1 Complete the sentences.

a)

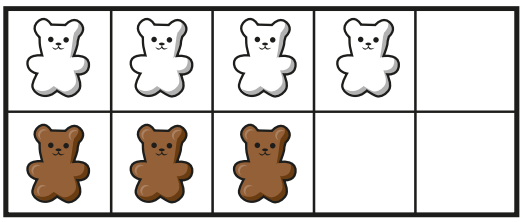

There are ☐ white bears.

There are ☐ brown bears.

There are ☐ bears altogether.

b)

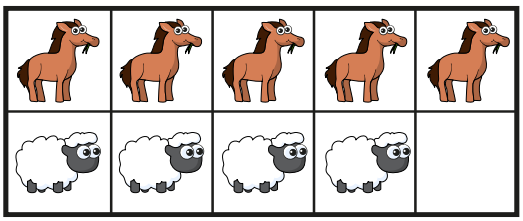

There are ☐ horses.

There are ☐ sheep.

There are ☐ animals altogether.

2 Draw counters to show the objects.

Complete the number sentences.

a) There are 5 yellow sweets and 2 green sweets.

How many sweets are there altogether?

$\square + \square = \square$

b) There is one blue car and eight red cars.

How many cars are there altogether?

$\square + \square = \square$

c)

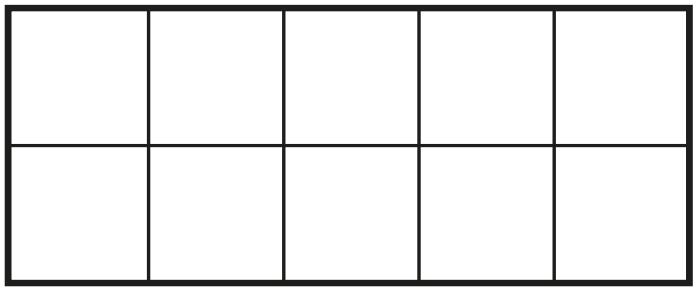

Tom has three apples and seven pears.

How many pieces of fruit does Tom have altogether?

☐ + ☐ = ☐

3 **a)** Sam has 2 sweets.

Ann has 6 sweets.

How many sweets do they have altogether?

☐ + ☐ = ☐

b) Ron has 2 dogs and 3 cats.

How many pets does he have altogether?

☐ + ☐ = ☐

© White Rose Maths 2019